I CINQUE SENSI

Collega con una freccia ogni **senso** all'**organo** giusto.

VISTA

GUSTO

TATTO

OLFATTO

UDITO

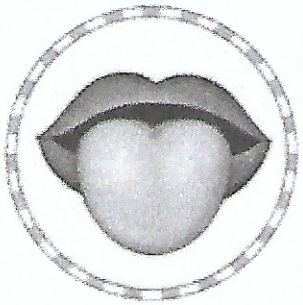

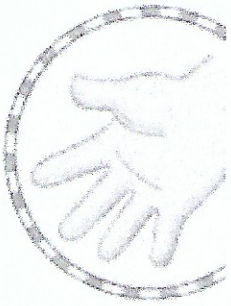

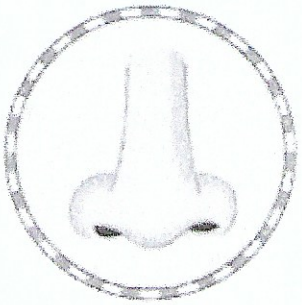

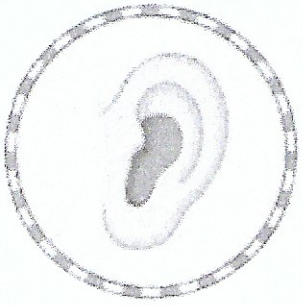

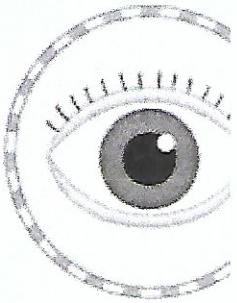

Osserva e scrivi sotto a ogni disegno il nome del **senso** che viene più usato.

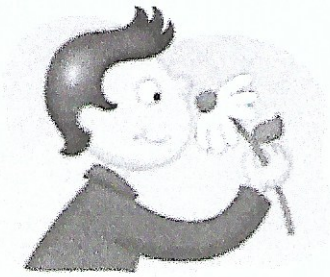

.....

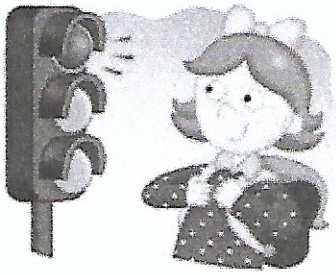

.....

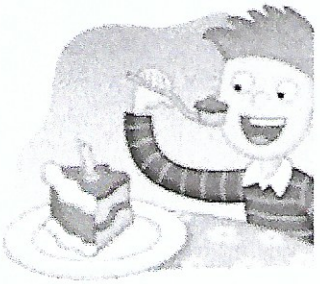

.....

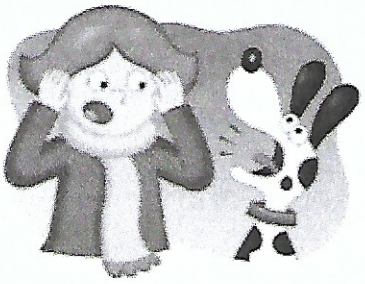

.....

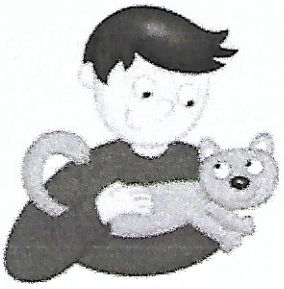

.....

PROBLEMI ILLUSTRATI CON LE ADDIZIONI

✐OSSERVA, RAGIONA, CONTA E RISPONDI.

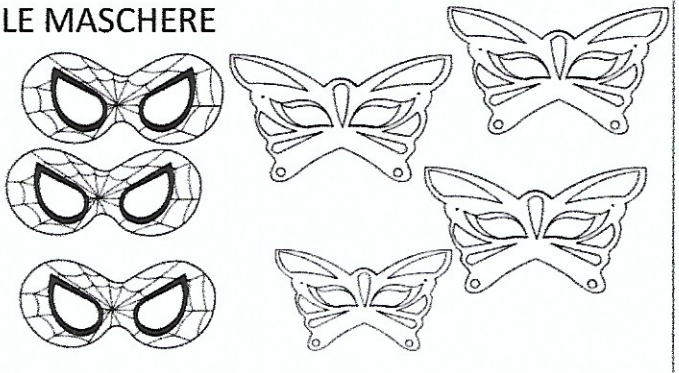

LE MASCHERE

QUANTE MASCHERE DA SPIDERMAN? ___
QUANTE MASCHERE DA FARFALLA? ___
QUANTE MASCHERE IN TUTTO? _____

RISOLVO IL PROBLEMA CON L'OPERAZIONE

___ + ___ = _____

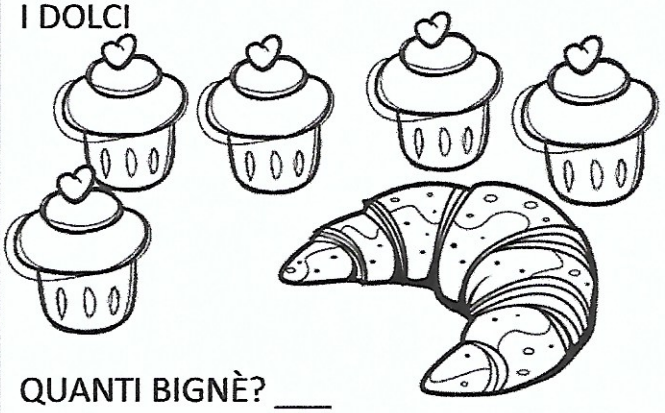

I DOLCI

QUANTI BIGNÈ? ___
QUANTI CORNETTI? ___
QUANTI DOLCI IN TUTTO? _____

RISOLVO IL PROBLEMA CON L'OPERAZIONE

___ + ___ = _____

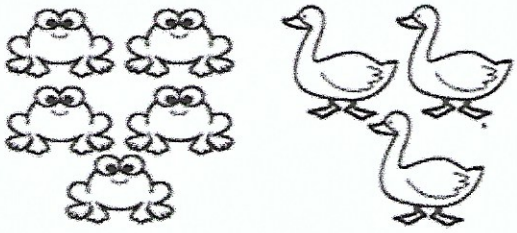

GLI ANIMALI

QUANTE RANE? ___
QUANTE PAPERE? ___
QUANTI ANIMALI IN TUTTO? _____

RISOLVO IL PROBLEMA CON L'OPERAZIONE

___ + ___ = _____

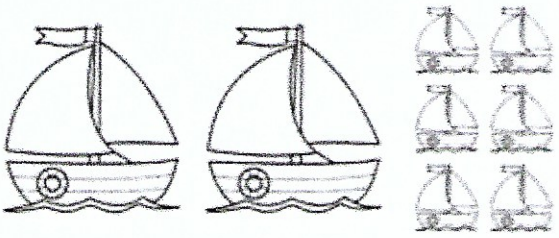

LE BARCHE

QUANTE BARCHE GRANDI? ___
QUANTE BARCHE PICCOLE? ___
QUANTE BARCHE IN TUTTO? _____

RISOLVO IL PROBLEMA CON L'OPERAZIONE

___ + ___ = _____

Collega a ciascun alveare le sue api.

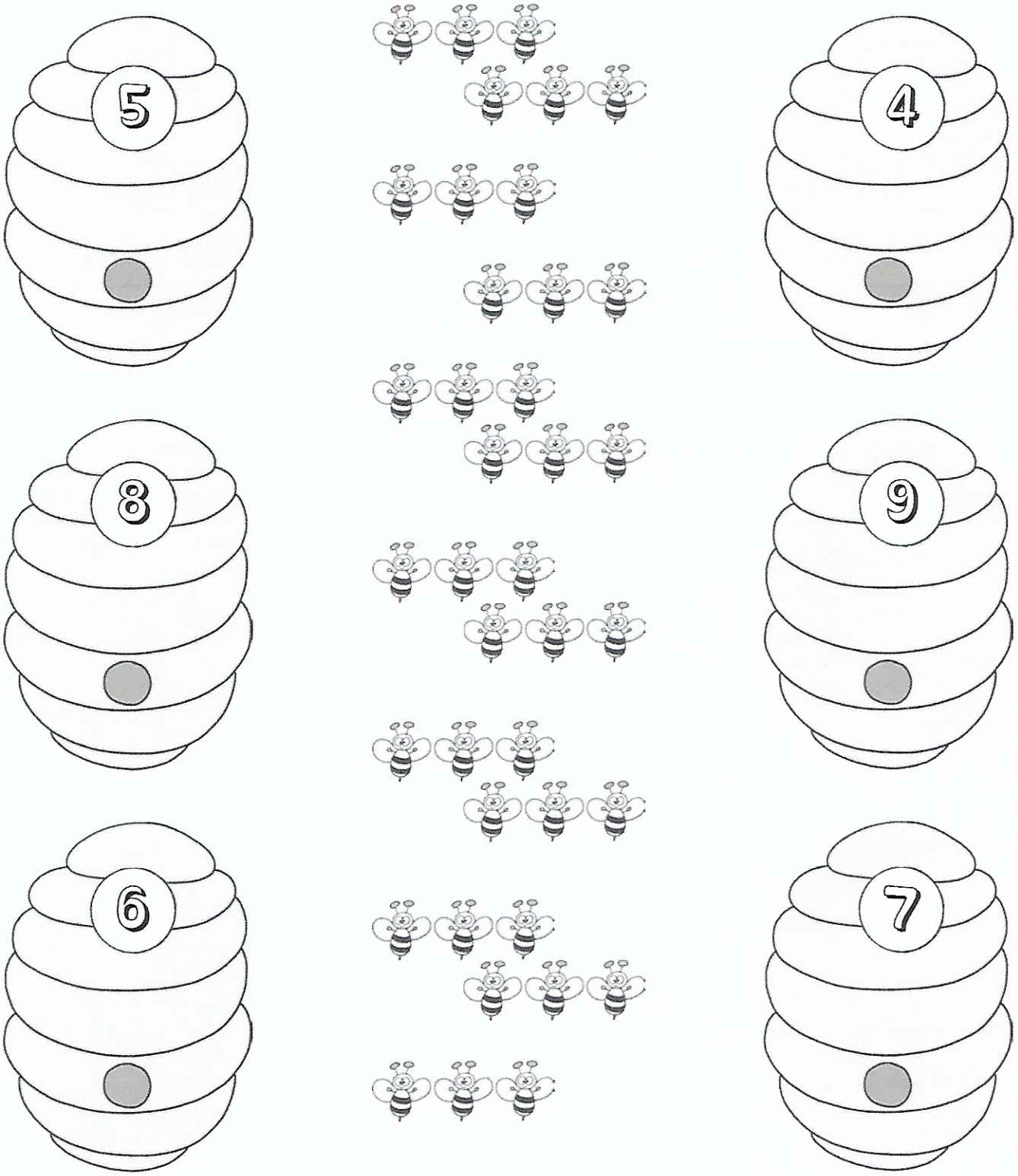

NOME: .....

Collega le quantità al numero corrispondente.

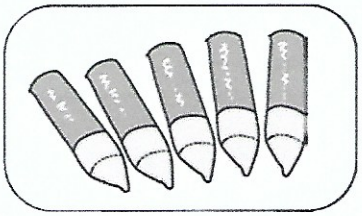

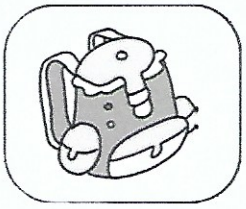

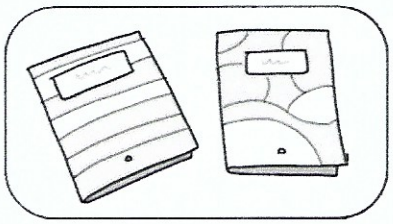

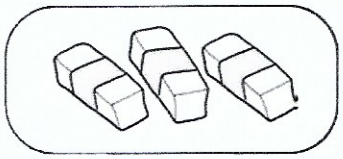

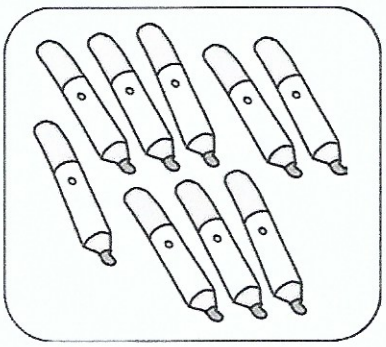

2

7

4

1

3

5

9

6

8

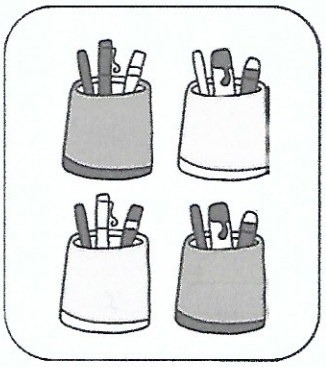

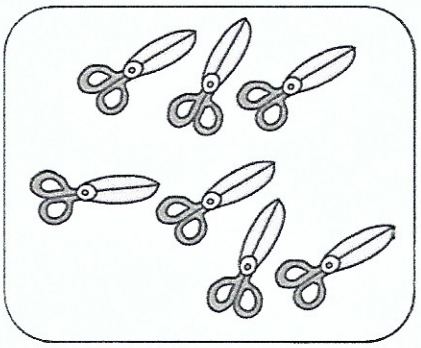

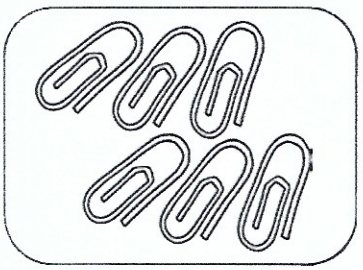

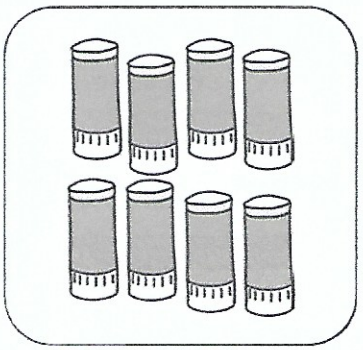

IL TRENINO DISTRATTO

Nonna Maria deve prendere il treno: sul biglietto c'è scritto di salire sul vagone **7**. Per aiutarla numera tu i vagoni del trenino!

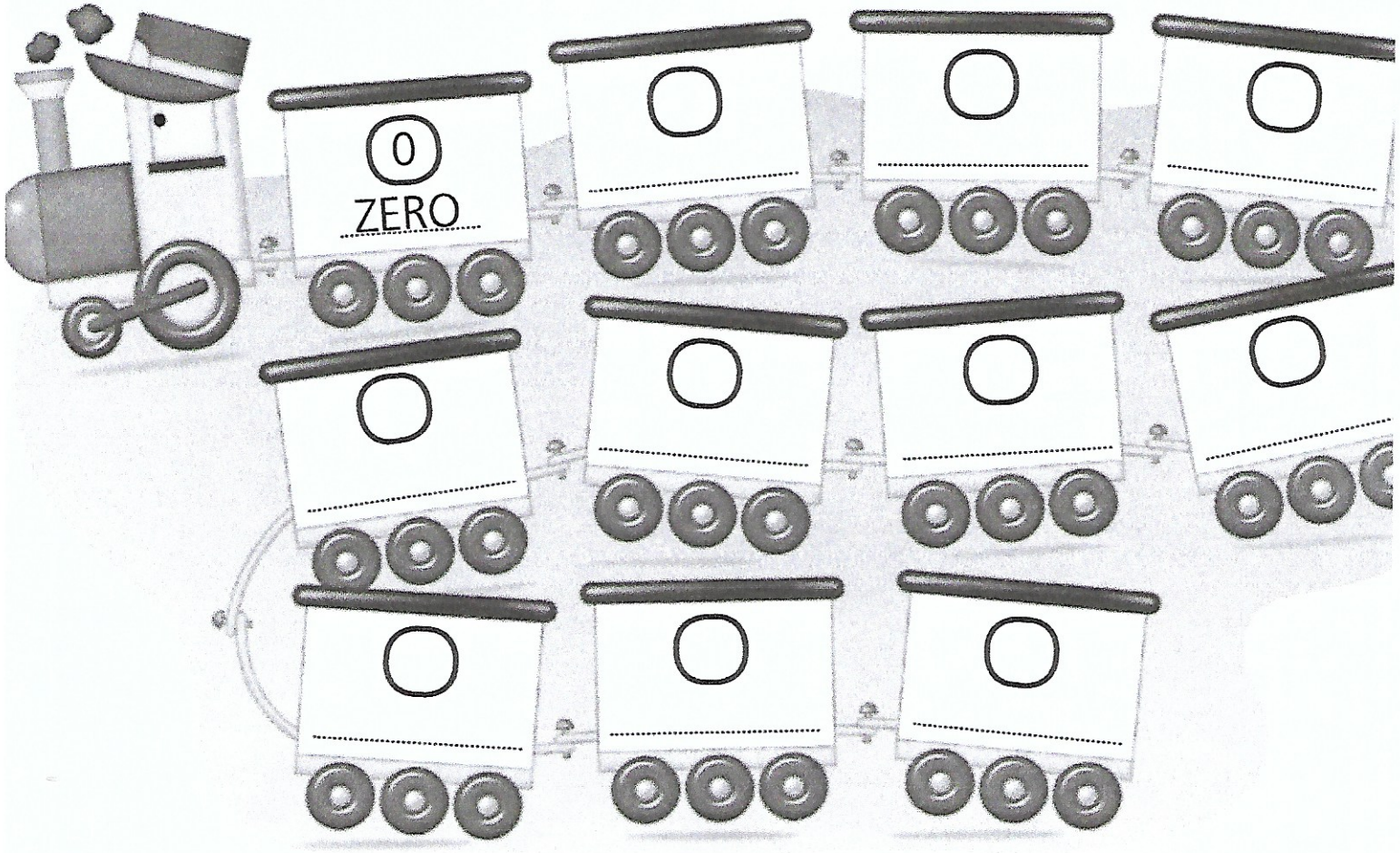

Completa il cruciverba: conta gli oggetti e scrivi il **numero** in lettere.

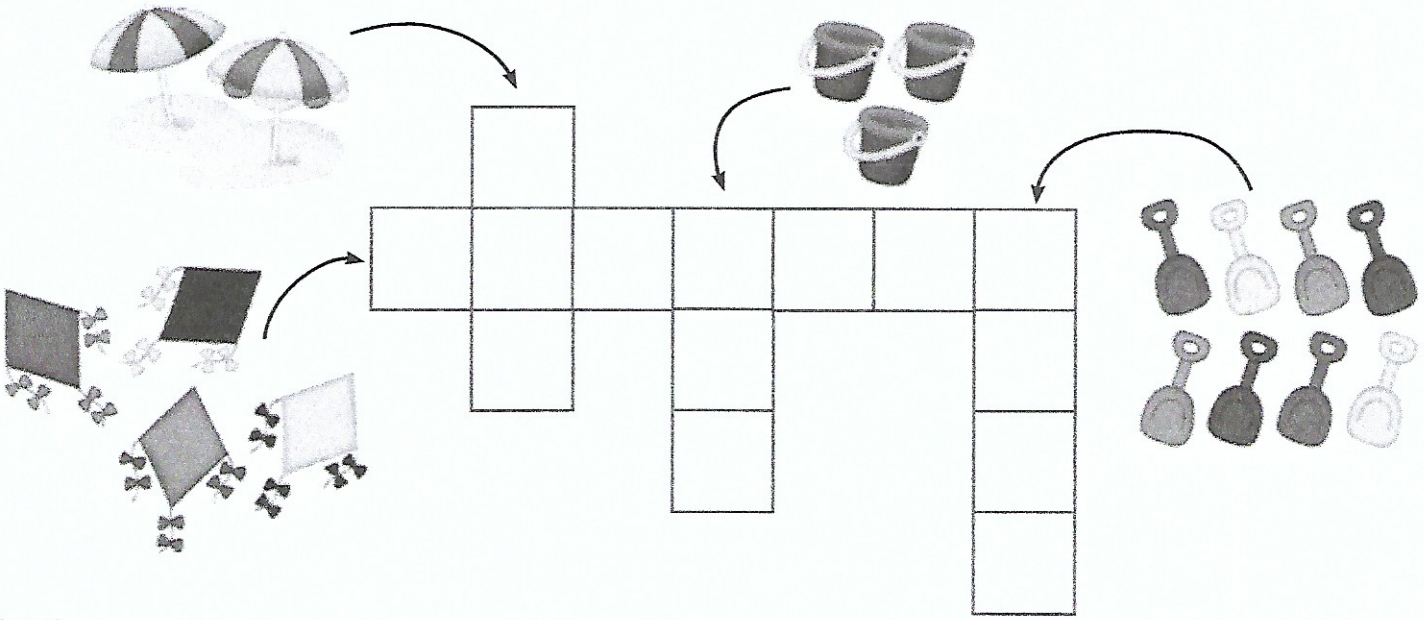

Qual è il numero minore? Colora la regione in cui si trova.

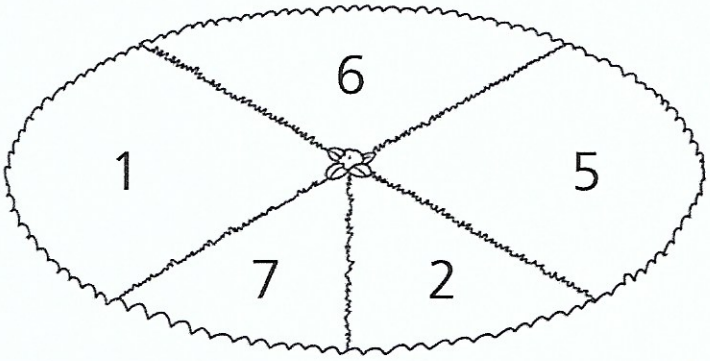

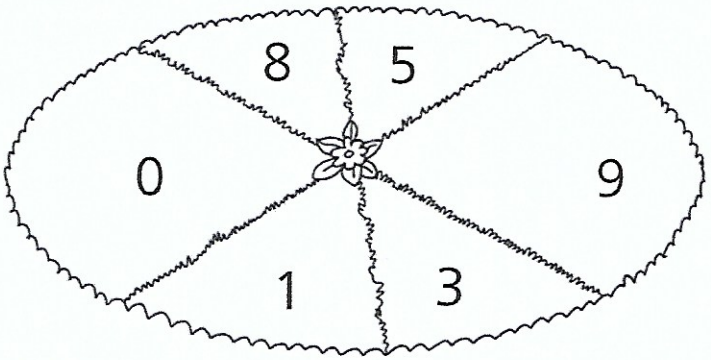

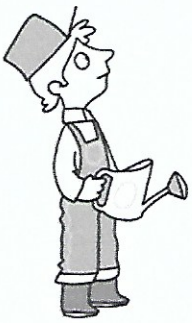

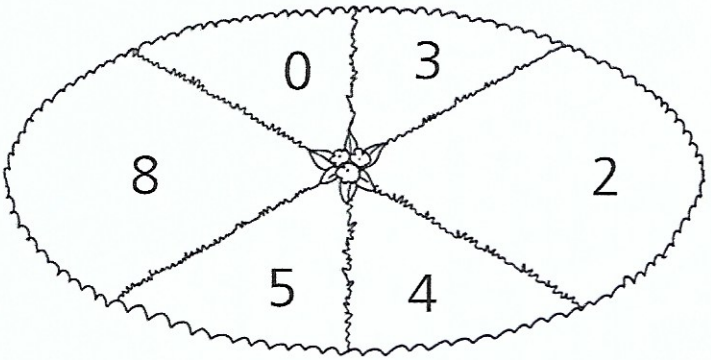

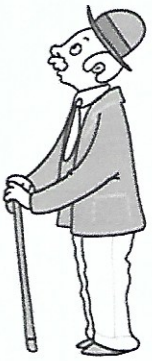

Riscrivi i numeri dal maggiore al minore.

8 0 3 5 2 6 1

..... > ..... > ..... > ..... > ..... > ..... > .....

Riscrivi i numeri dal minore al maggiore.

7 2 9 0 5 3 6

..... < ..... < ..... < ..... < ..... < ..... < .....

NOME: .....