A · a · a · · · · · · ·

a · a ·

B · b ·

C · c ·

D · d

E · e

F · f

G · g

H · h

I · i

L · l

M · m

N · n

O · o

P · p

Q · q

R · r

S · s

T · t

U · u

V · v

Z · z

NUMERO PRECEDENTE

1

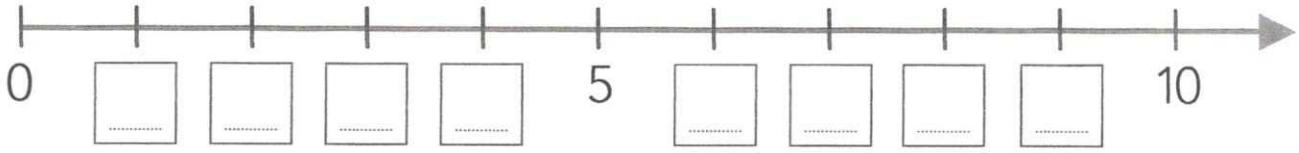

COMPLETA LA LINEA DEI NUMERI.

2

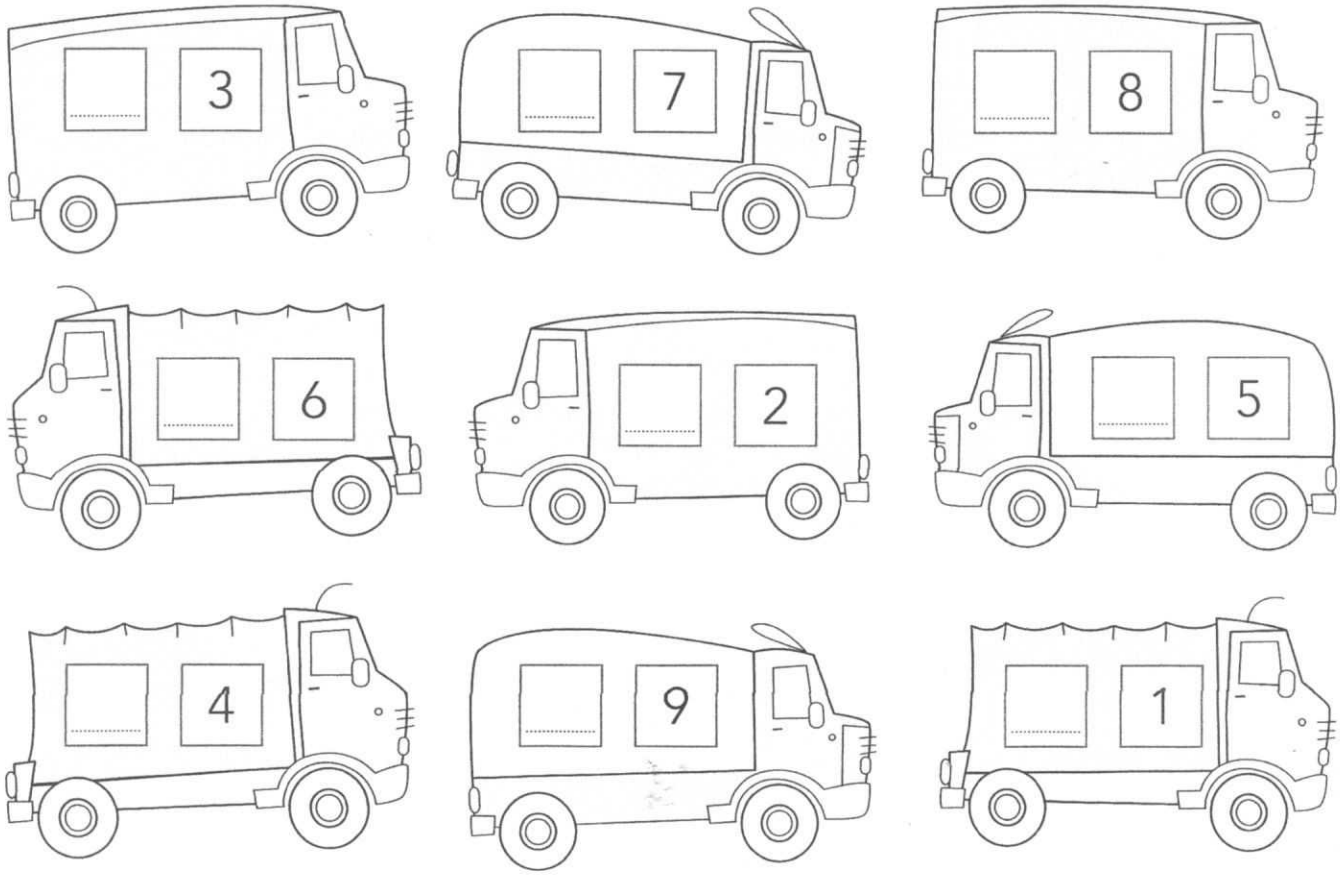

COMPLETA: SCRIVI IL NUMERO CHE VIENE PRIMA, CIOÈ IL NUMERO **PRECEDENTE**.

3 SCRIVI I NUMERI **PRECEDENTI**.

						6

				4

								8

	1

NUMERO SUCCESSIVO

1

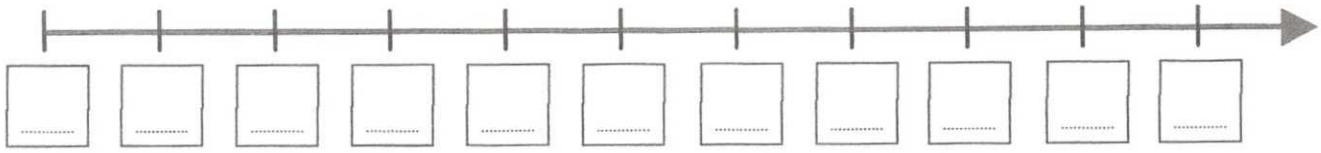

COMPLETA LA LINEA DEI NUMERI.

2

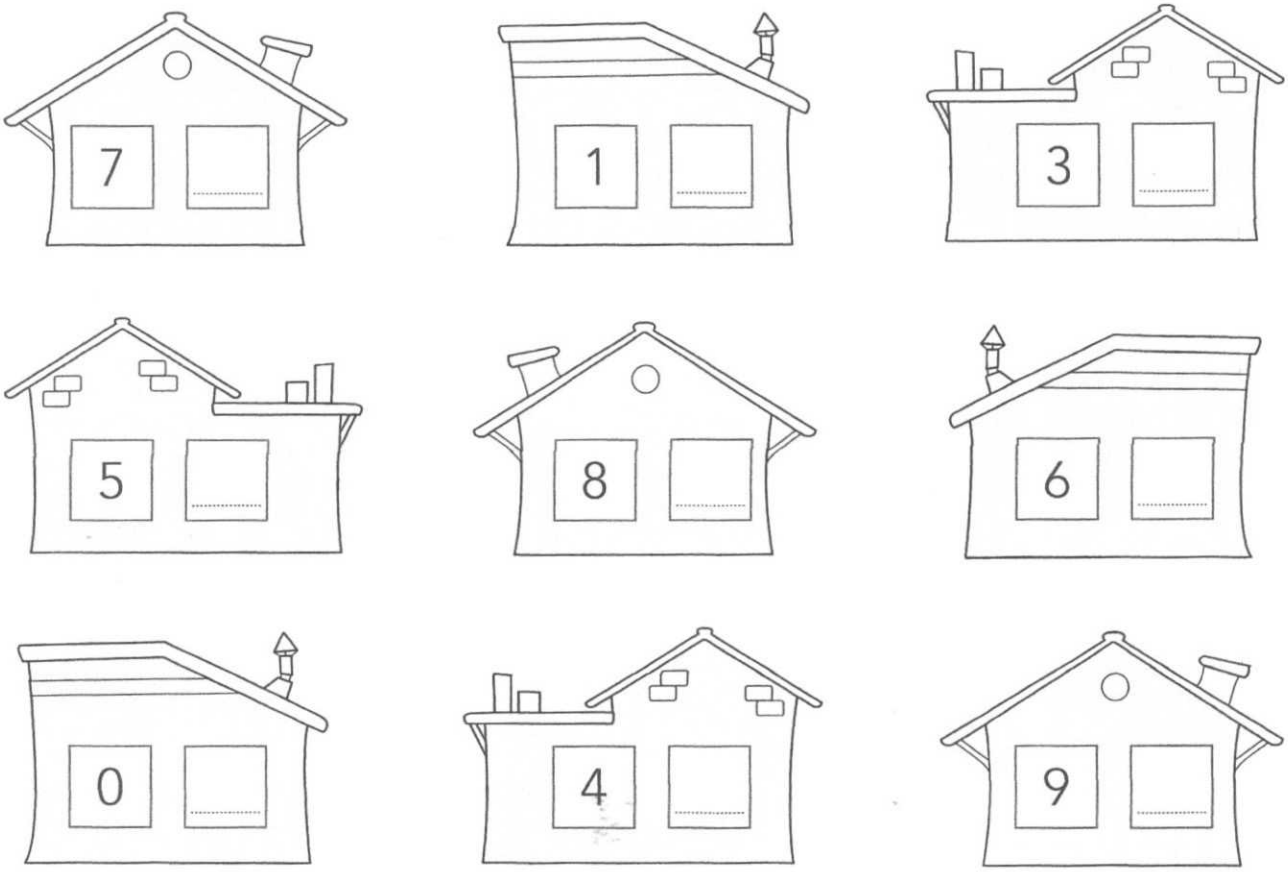

COMPLETA: SCRIVI IL NUMERO CHE VIENE DOPO, CIOÈ IL NUMERO **SUCCESSIVO**.

3 SCRIVI I NUMERI **SUCCESSIVI**.

3				

0								

4						

7		

③ DATA

:

:

SCRIVI I NUMERI CHE PRECEDONO E CHE SEGUONO

				4						

							7			

SCRIVI IL NUMERO PRECEDENTE E IL SUCCESSIVO

	2			7	
	5			4	
	8			6	

④

DISEGNA **TANTE** FORME **QUANTE** NE INDICA IL NUMERO COLORA

7 ·

3 ·

4 ·

5 ·

6 ·

9 ·

8 ·

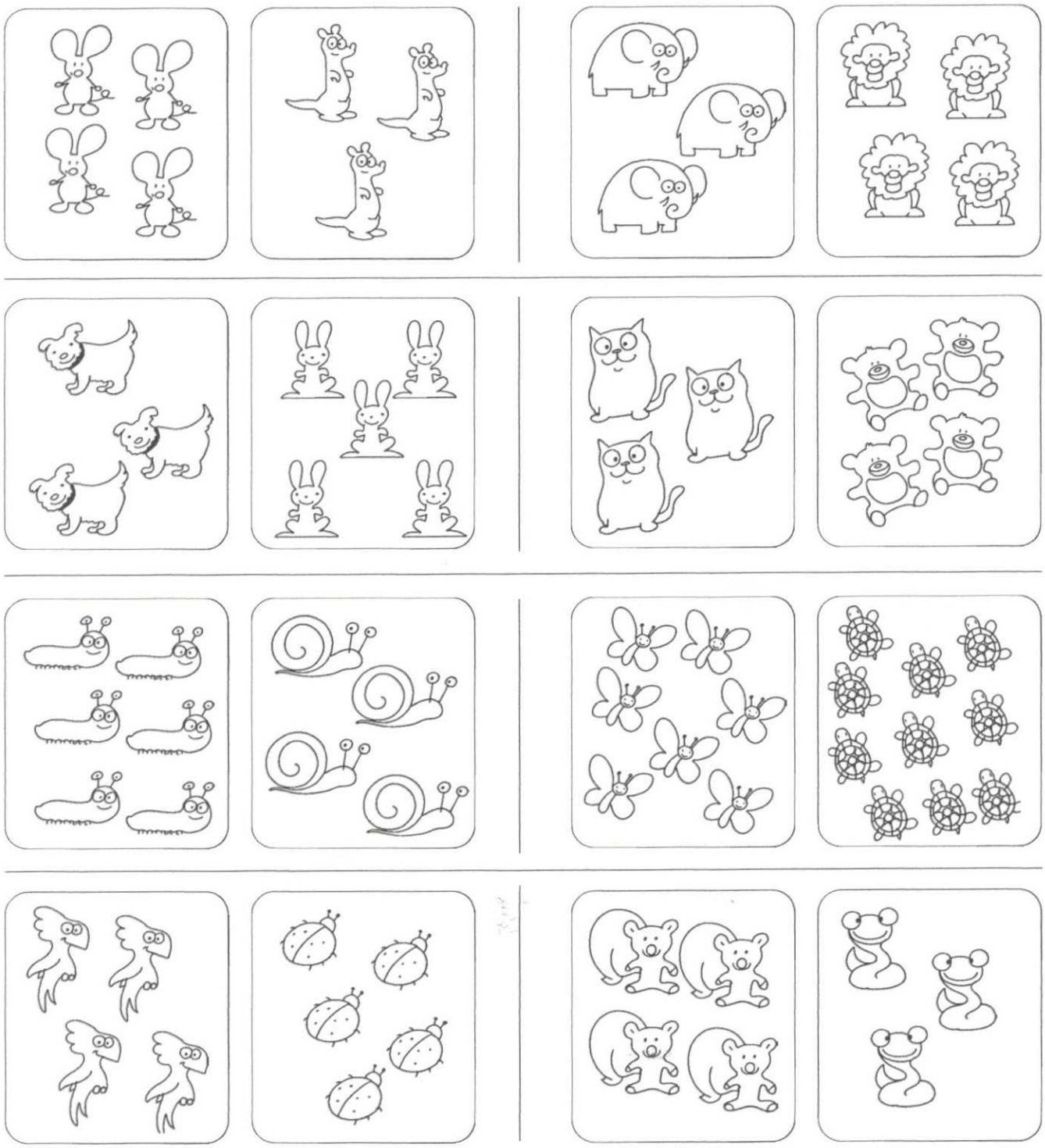

5 **Colora gli animali che sono di più.**

6

Indovina il numero di cerchi colorati senza contare.

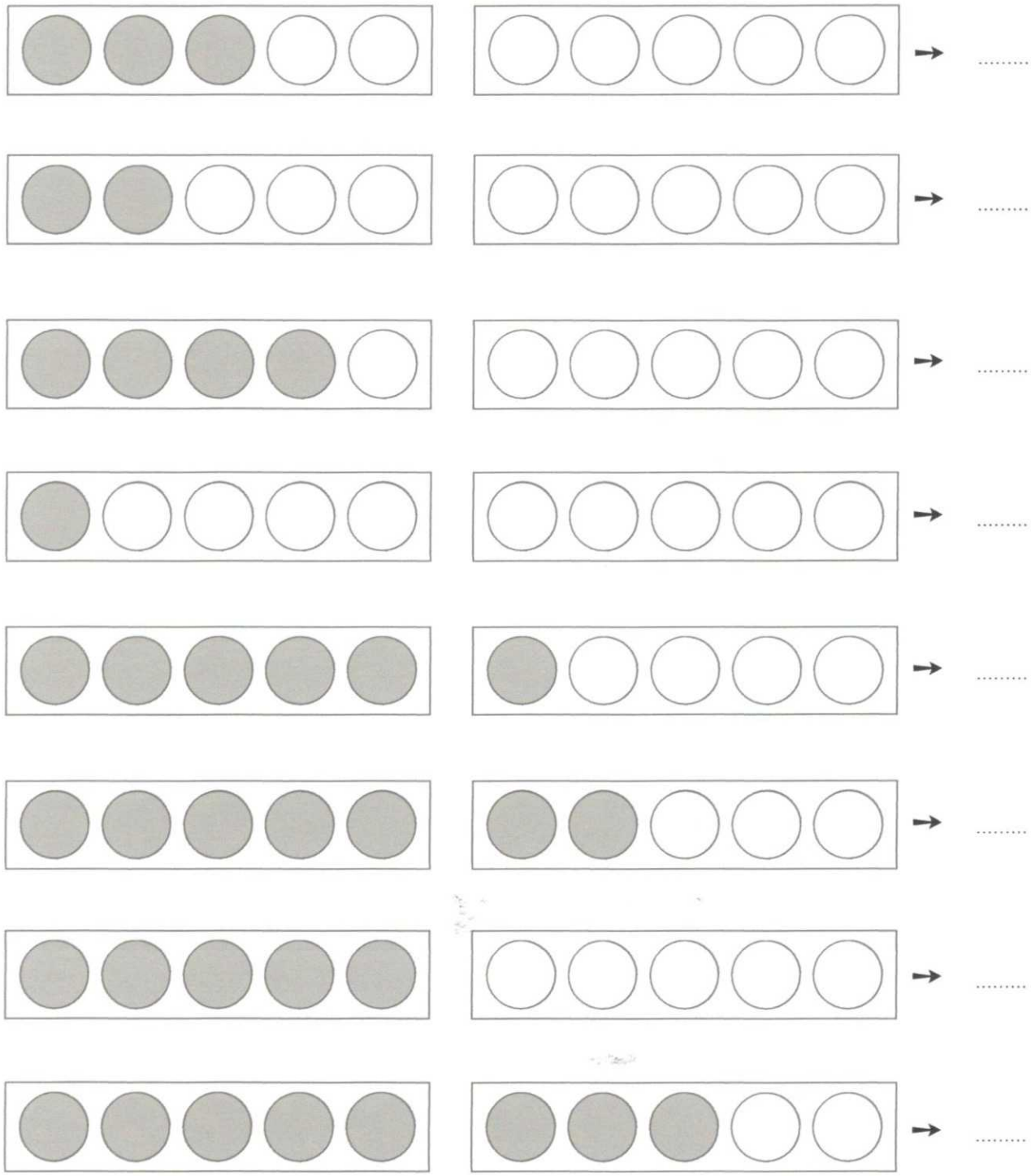